Name :

Class :

WHICH HAS MORE FOOD?

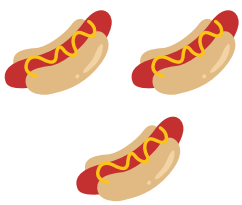

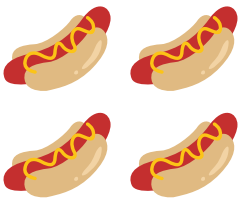

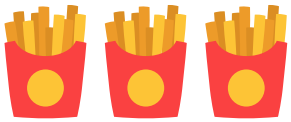

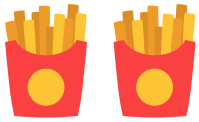

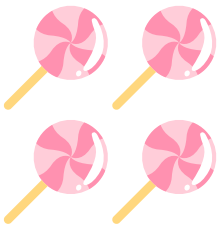

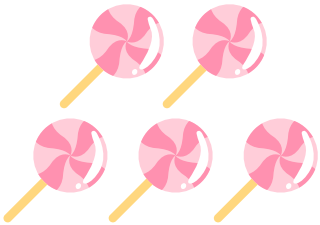

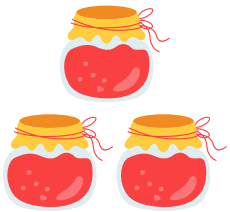

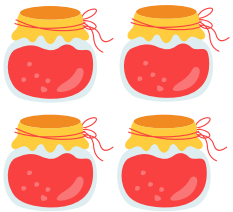

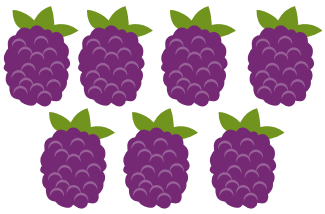

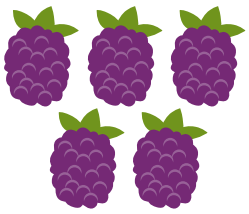

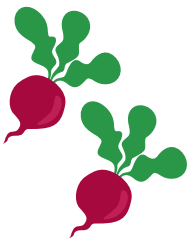

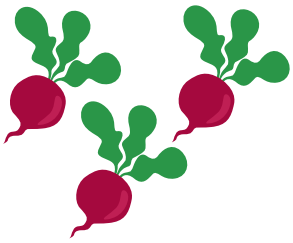

Count the Foods in each box. Put a checkmark on the circle which has more Foods.

Name :

Class :

WHICH HAS MORE FOOD?

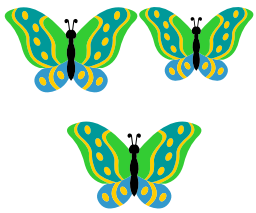

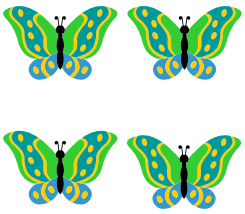

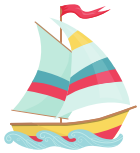

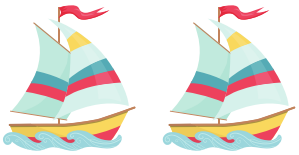

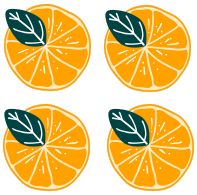

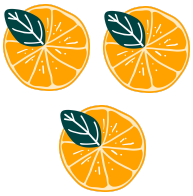

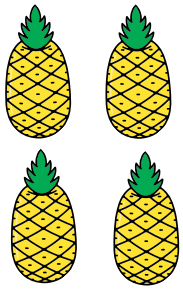

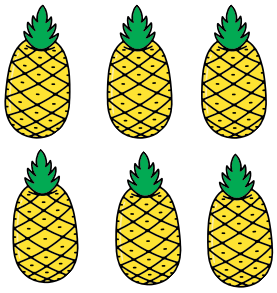

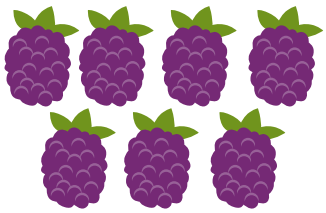

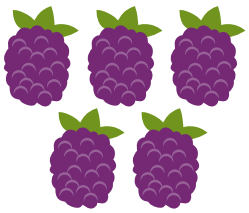

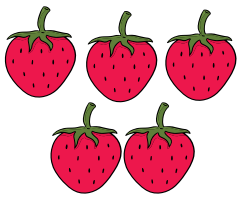

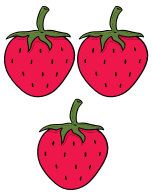

Count the Foods in each box. Put a checkmark on the circle which has more Foods.