Name _____ **Date** _____

GRAPHING

Find and graph the items listed. Then answer the questions below.

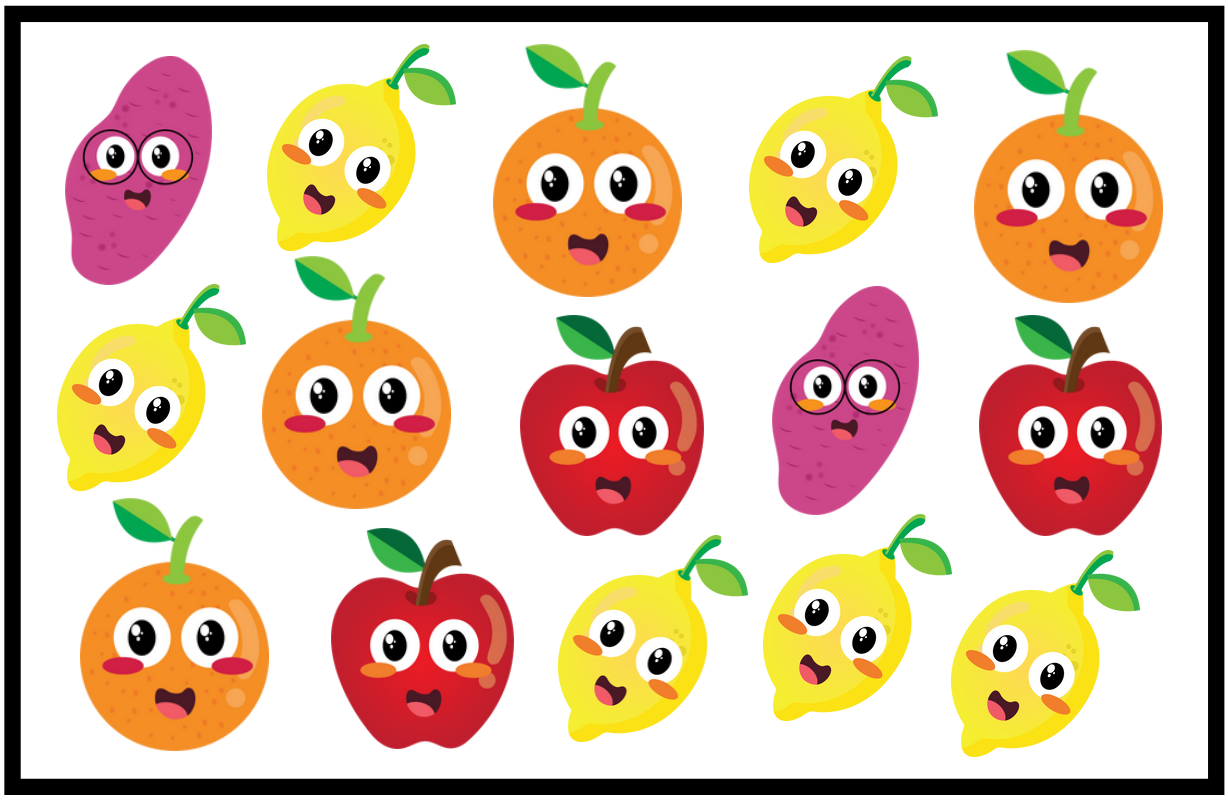

10				
9				
8				
7				
6				
5				
4				
3				
2				
1				

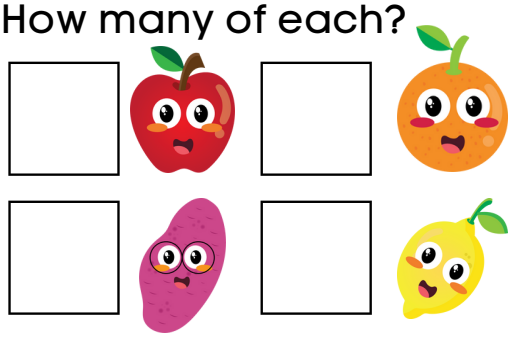

How many of each?

Which item did you find the most of?

_____

Which item did you find the least of?

_____

Name _____ **Date** _____

GRAPHING

Find and graph the items listed. Then answer the questions below.

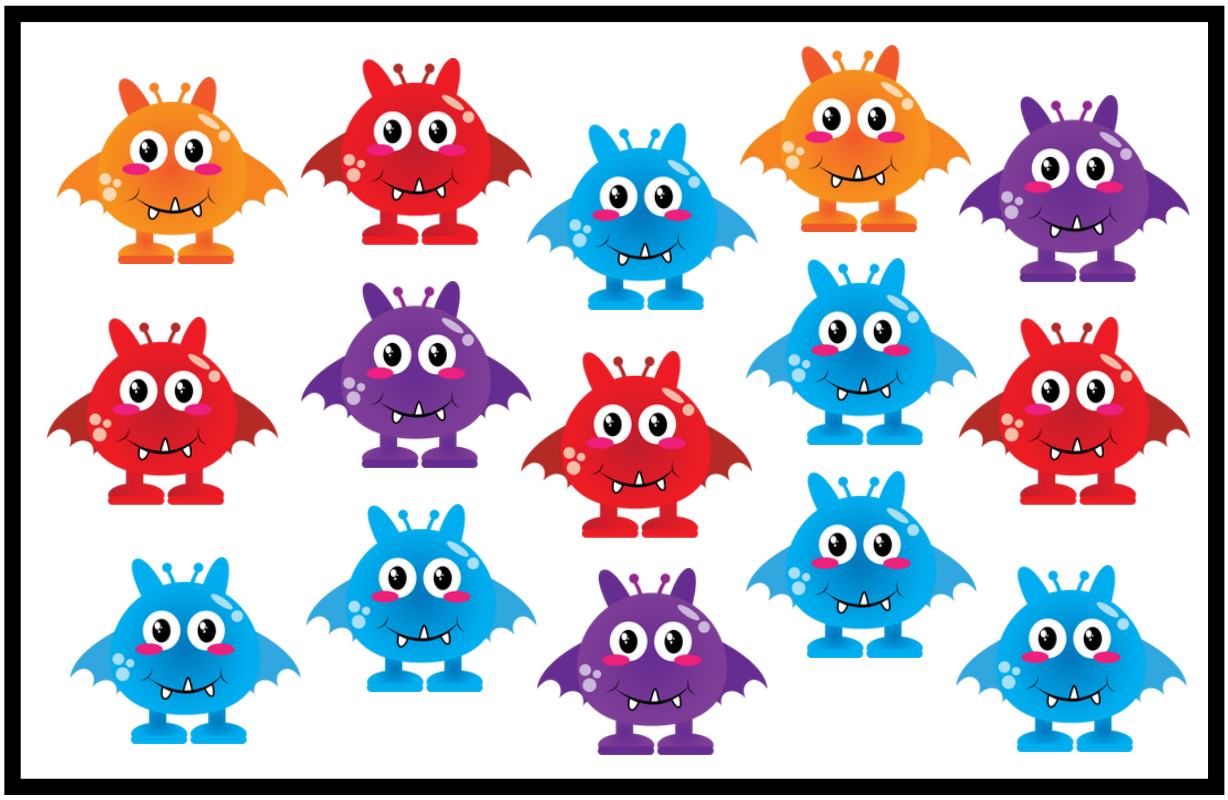

10				
9				
8				
7				
6				
5				
4				
3				
2				
1				

How many of each?

☐ 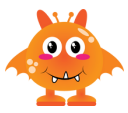 ☐ 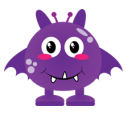

☐ 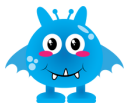 ☐ 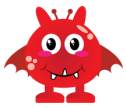

Which item did you find the most of?

_____

Which item did you find the least of?

_____

Name _____ **Date** _____

GRAPHING

Find and graph the items listed. Then answer the questions below.

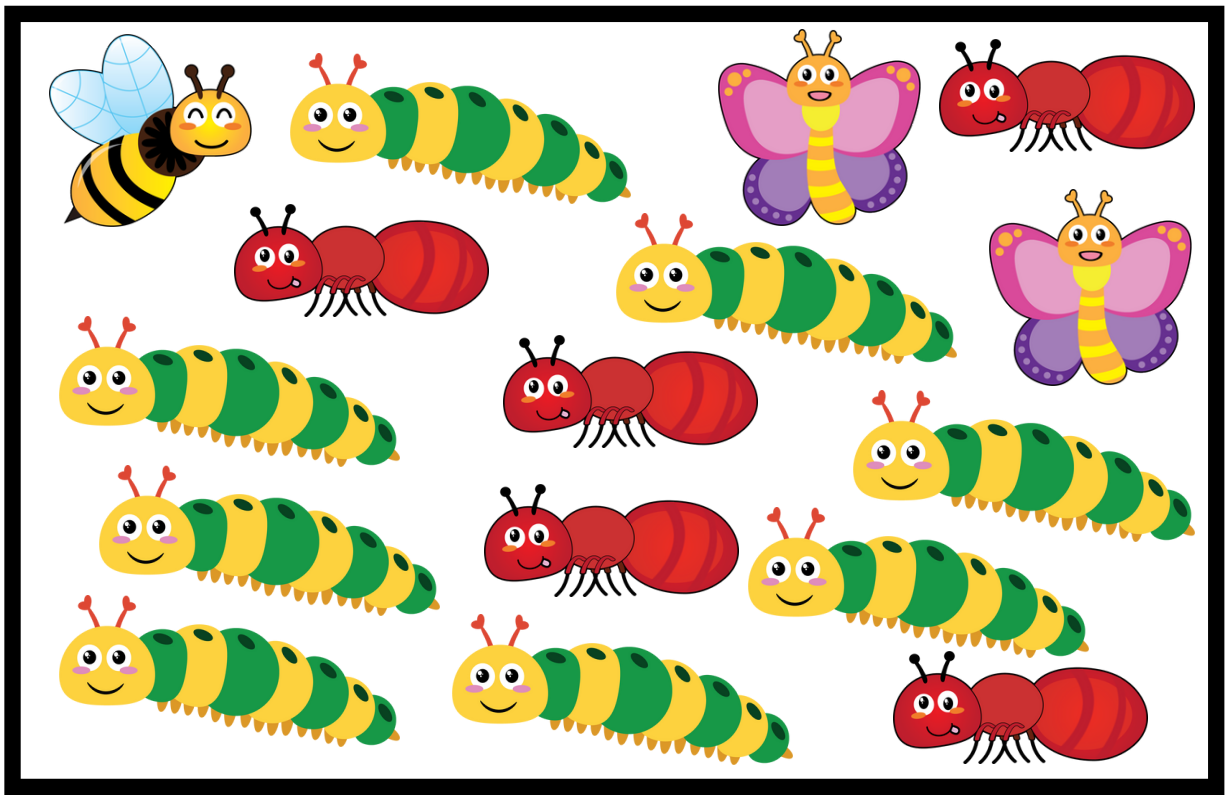

10				
9				
8				
7				
6				
5				
4				
3				
2				
1				

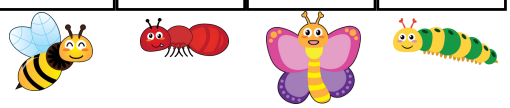

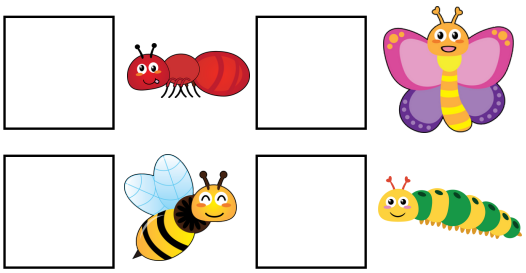

How many of each?

Which item did you find the most of?

_____

Which item did you find the least of?

_____

Name _____ **Date** _____

GRAPHING

Find and graph the items listed. Then answer the questions below.

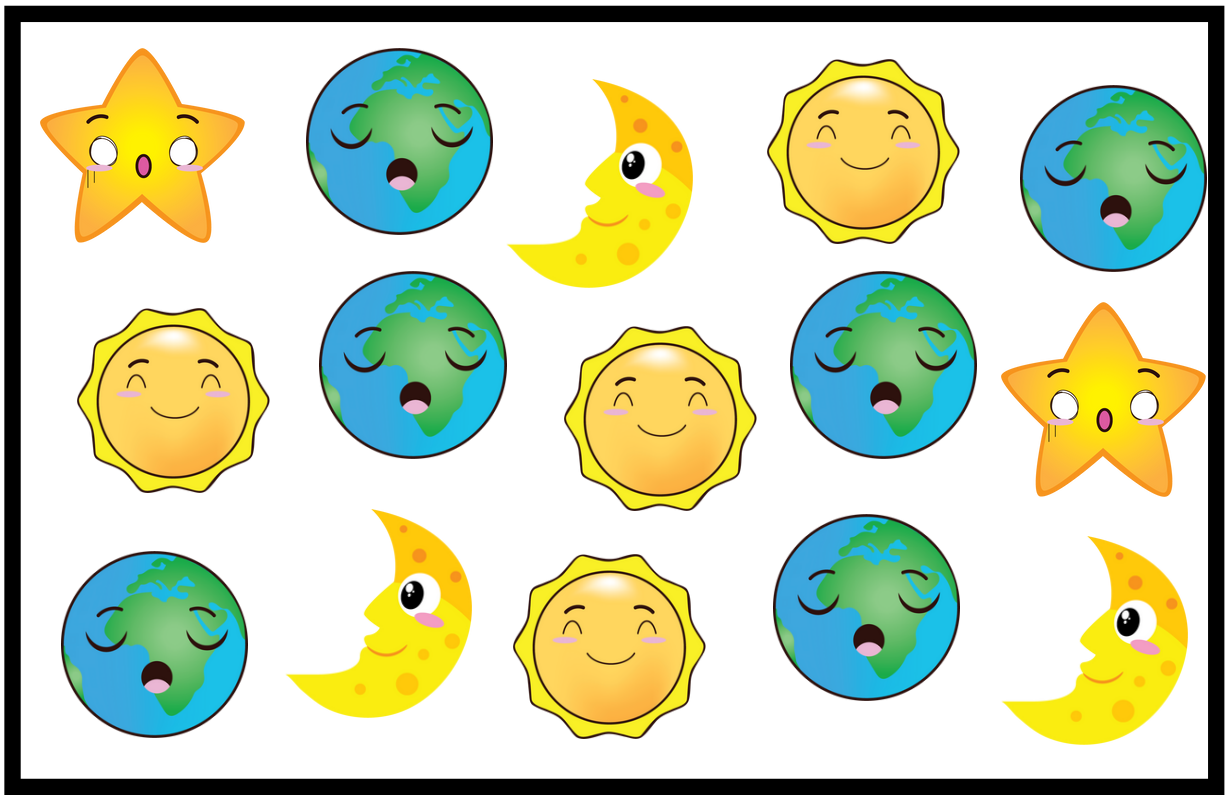

10				
9				
8				
7				
6				
5				
4				
3				
2				
1				

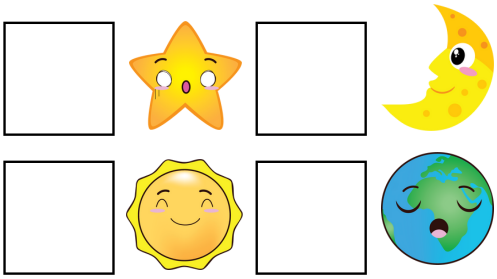

How many of each?

Which item did you find the most of?

_____

Which item did you find the least of?

_____

Name _____ Date _____

GRAPHING

Find and graph the items listed. Then answer the questions below.

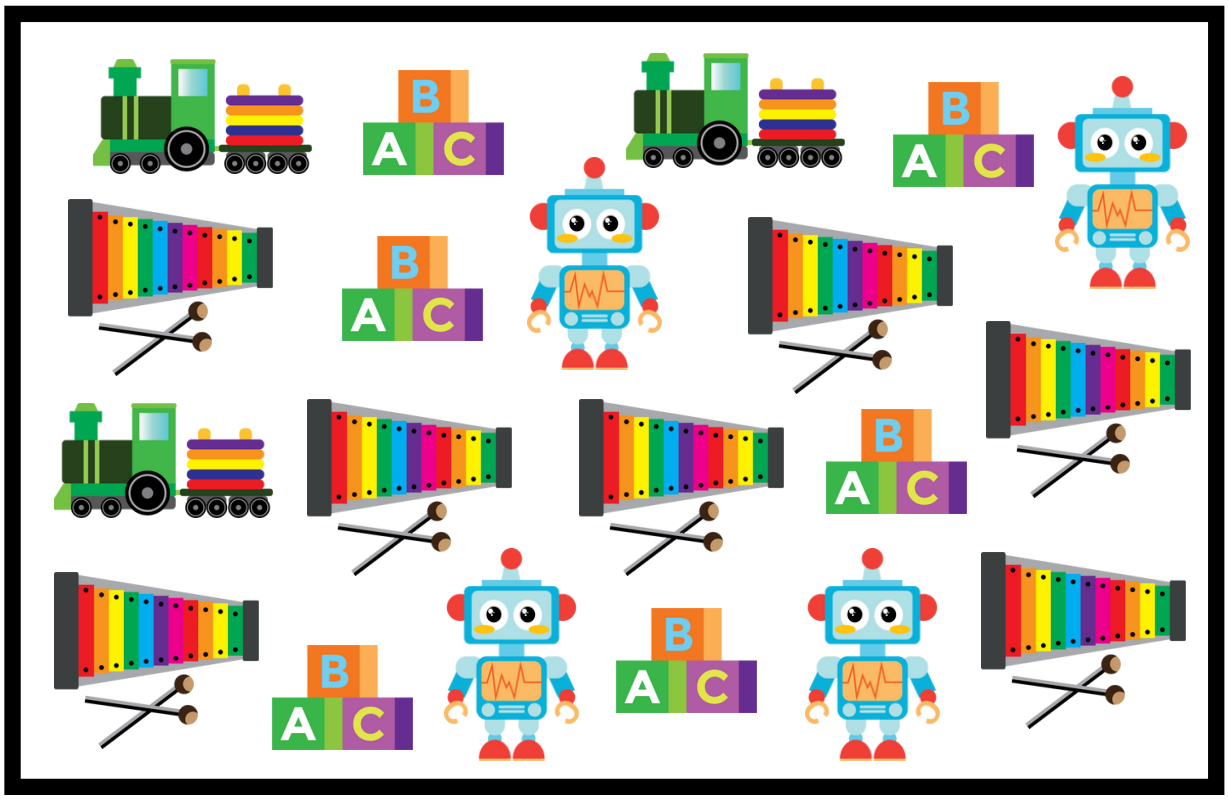

10				
9				
8				
7				
6				
5				
4				
3				
2				
1				

How many of each?

Which item did you find the most of?

_____

Which item did you find the least of?

_____